Lesson 12-5

Example 1 Misleading Graphs

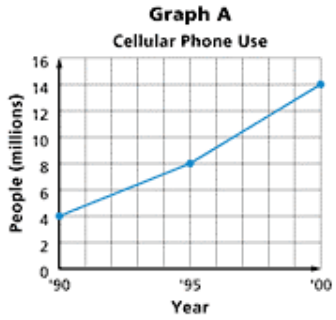

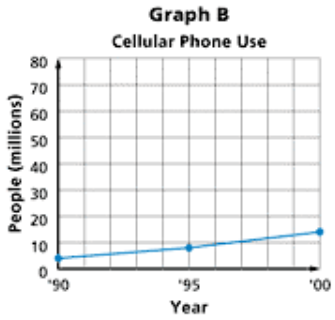

CELLULAR PHONES The graphs show the growth in the use of cellular phones.

a. Why do the graphs look different?

b. Which graph appears to show a greater increase in the use of cellular phones?

Example 2 Misleading Bar Graphs

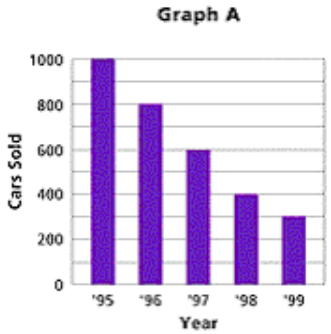

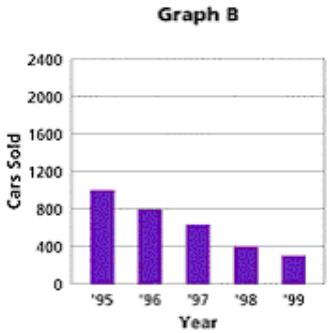

CAR SALES The graphs show the number of cars sold each year by a particular car dealer.

Explain why the graphs look different.